NOM :	Prénom :	Date :

CM1 | NOTE : / 20

GÉOMÉTRIE EXERCICES

N° 10

1–

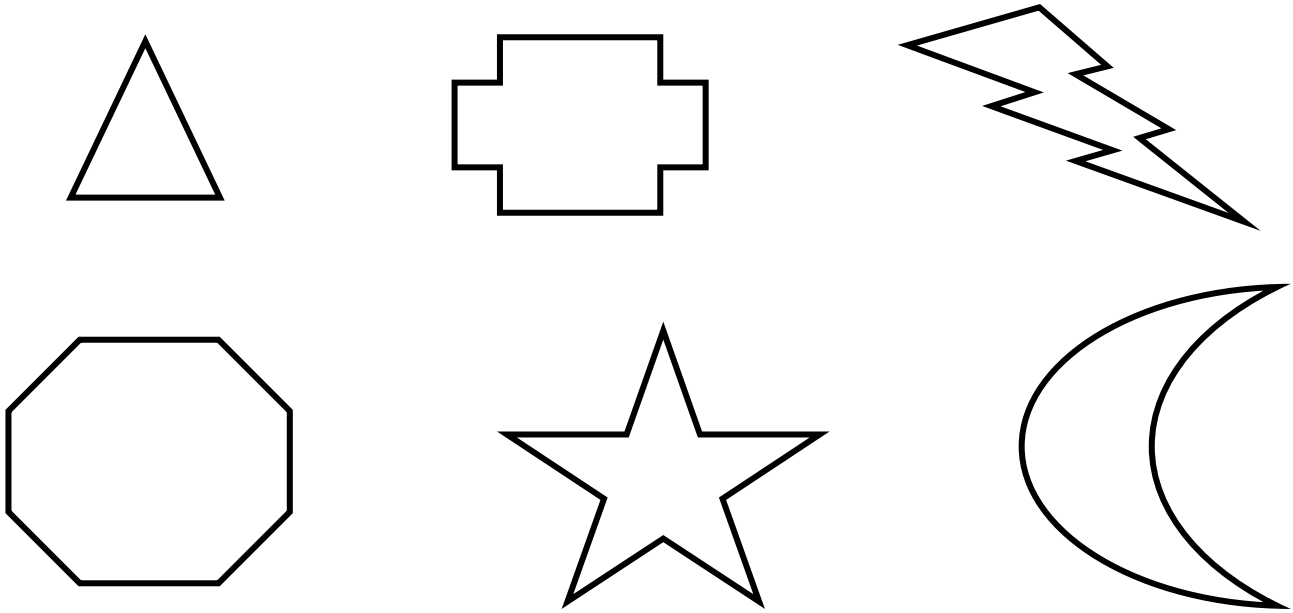

Parmi les polygones dessinés, colorie en bleu les polygones convexes et en vert les polygones concaves

/6

2–

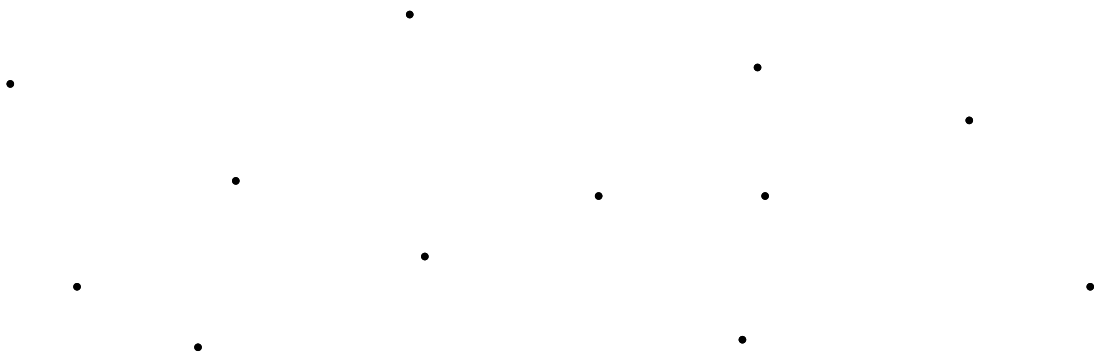

En reliant 7 points (que tu choisis) entre eux, dessine un polygone convexe

/7

3–

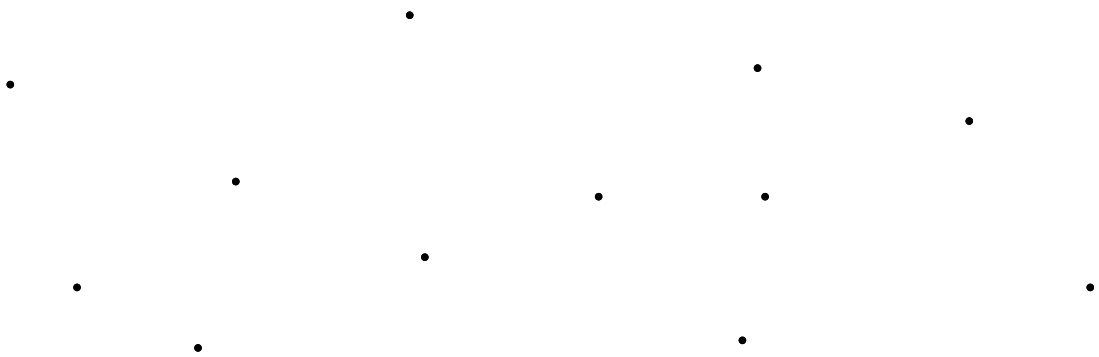

En reliant 7 points (que tu choisis) entre eux, dessine un polygone concave

/7